Reading Coordinate Planes Name:

Determine which coordinate plane answers each question.

A.

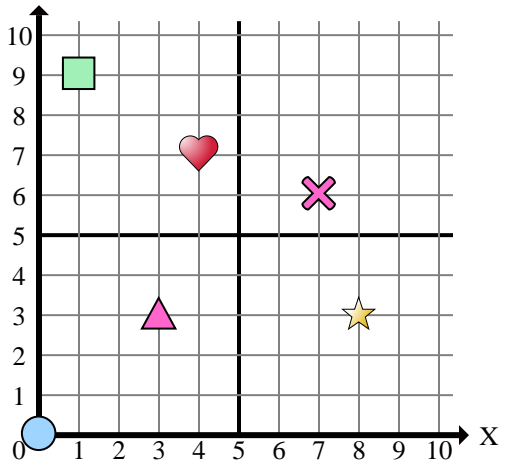

B.

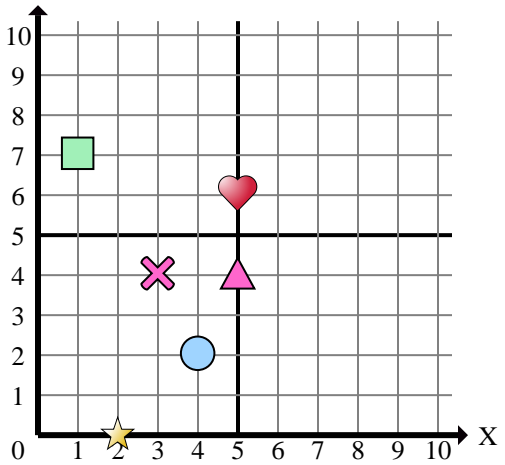

C.

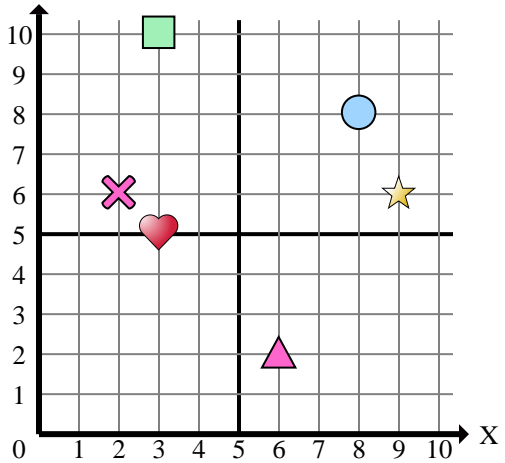

D.

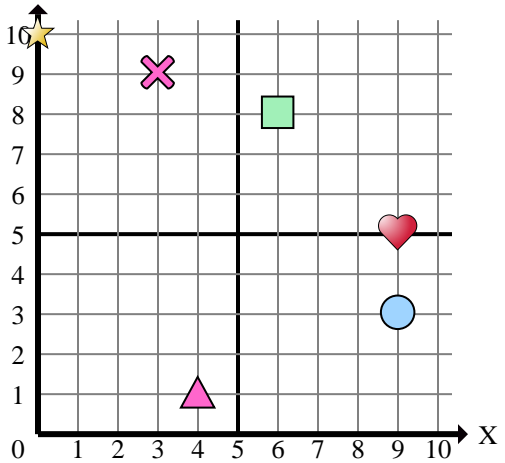

1) Which coordinate plane has a shape at (5 , 4)?

2) Which coordinate plane has a shape at (3 , 10)?

3) Which coordinate plane has a shape at (2 , 0)?

4) Which coordinate plane has a shape at (8 , 8)?

5) Which coordinate plane has a shape at (9 , 6)?

6) Which coordinate plane has a shape at (0 , 10)?

7) Which coordinate plane has a shape at (3 , 4)?

8) Which coordinate plane has a shape at (3 , 5)?

9) Which coordinate plane has a shape at (7 , 6)?

10) Which coordinate plane has a shape at (4 , 7)?

11) Which coordinate plane has a shape at (6 , 8)?

12) Which coordinate plane has a shape at (3 , 3)?

13) Which coordinate plane has a shape at (4 , 1)?

14) Which coordinate plane has a shape at (6 , 2)?

15) Which coordinate plane has a shape at (0 , 0)?

Answers

1. _____
2. _____
3. _____
4. _____
5. _____
6. _____
7. _____
8. _____
9. _____
10. _____
11. _____
12. _____
13. _____
14. _____
15. _____

1-10	93	87	80	73	67	60	53	47	40	33
11-15	27	20	13	7	0					

Reading Coordinate Planes

Name: **Answer Key**

Determine which coordinate plane answers each question.

A.

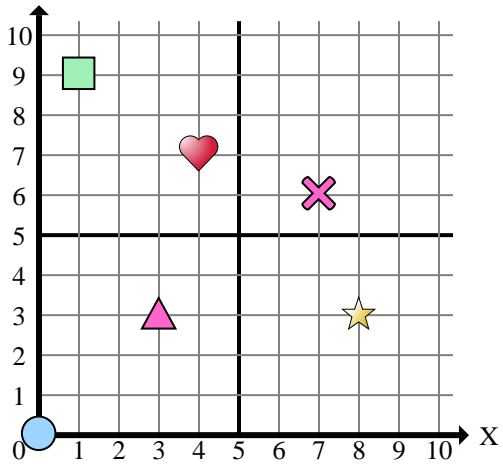

B.

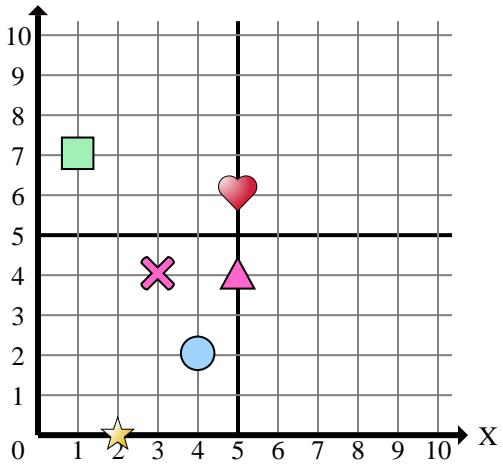

C.

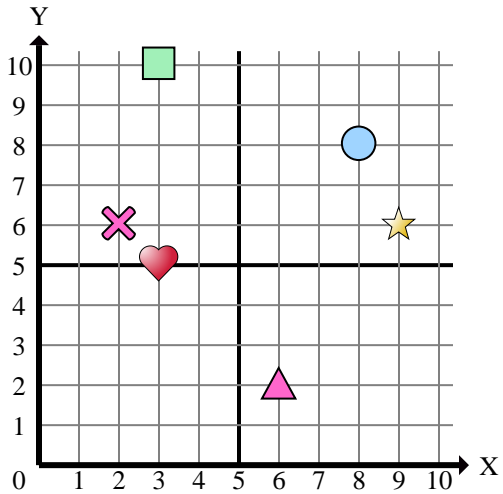

D.

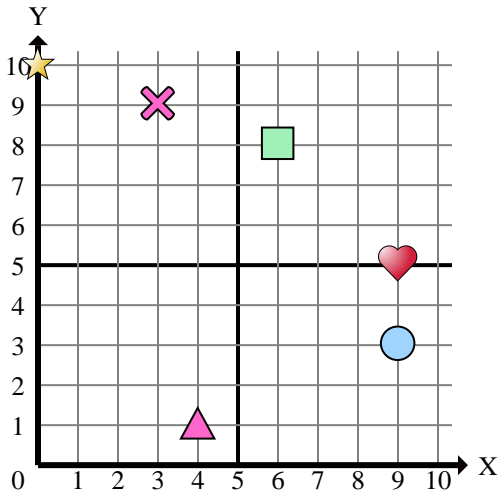

1) Which coordinate plane has a shape at (5 , 4)?

2) Which coordinate plane has a shape at (3 , 10)?

3) Which coordinate plane has a shape at (2 , 0)?

4) Which coordinate plane has a shape at (8 , 8)?

5) Which coordinate plane has a shape at (9 , 6)?

6) Which coordinate plane has a shape at (0 , 10)?

7) Which coordinate plane has a shape at (3 , 4)?

8) Which coordinate plane has a shape at (3 , 5)?

9) Which coordinate plane has a shape at (7 , 6)?

10) Which coordinate plane has a shape at (4 , 7)?

11) Which coordinate plane has a shape at (6 , 8)?

12) Which coordinate plane has a shape at (3 , 3)?

13) Which coordinate plane has a shape at (4 , 1)?

14) Which coordinate plane has a shape at (6 , 2)?

15) Which coordinate plane has a shape at (0 , 0)?

Answers

1. **B**
2. **C**
3. **B**
4. **C**
5. **C**
6. **D**
7. **B**
8. **C**
9. **A**
10. **A**
11. **D**
12. **A**
13. **D**
14. **C**
15. **A**

1-10	93	87	80	73	67	60	53	47	40	33
11-15	27	20	13	7	0					

Reading Coordinate Planes Name:

Determine which coordinate plane answers each question.

A.

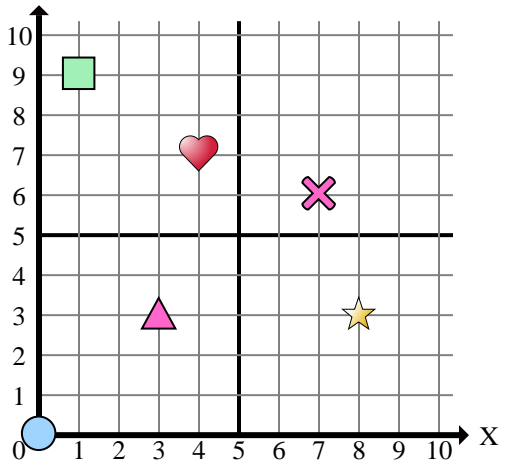

B.

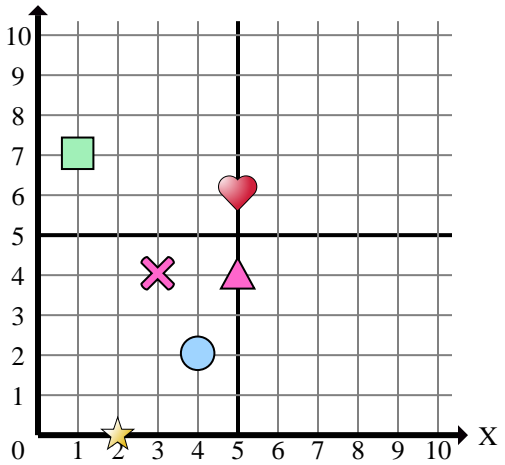

C.

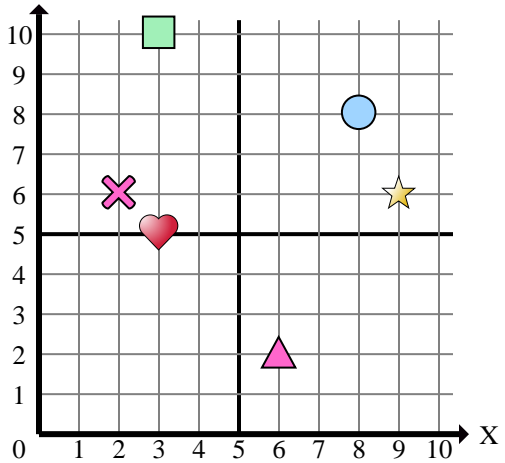

D.

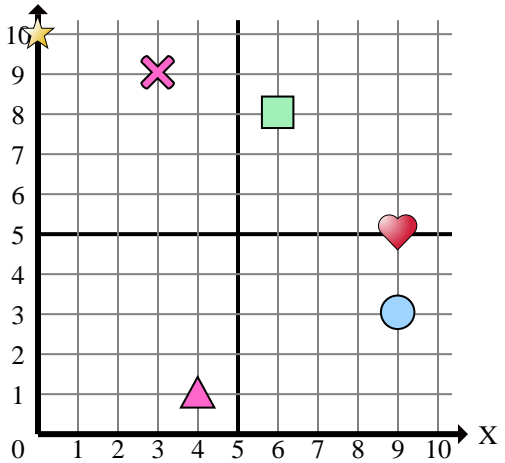

1) Which coordinate plane has a triangle at (5 , 4)?

2) Which coordinate plane has a rectangle at (3 , 10)?

3) Which coordinate plane has a star at (2 , 0)?

4) Which coordinate plane has a circle at (8 , 8)?

5) Which coordinate plane has a star at (9 , 6)?

6) Which coordinate plane has a star at (0 , 10)?

7) Which coordinate plane has a cross at (3 , 4)?

8) Which coordinate plane has a heart at (3 , 5)?

9) Which coordinate plane has a cross at (7 , 6)?

10) Which coordinate plane has a heart at (4 , 7)?

Answers

1. _____
2. _____
3. _____
4. _____
5. _____
6. _____
7. _____
8. _____
9. _____
10. _____

1-10	90	80	70	60	50	40	30	20	10	0